THE PIGEONHOLE PRINCIPLE

MARK FLANAGAN

School of Electrical, Electronic and Communications Engineering

University College Dublin

The Pigeonhole Principle: If $n+1$ objects are placed into n boxes, then some box contains at least 2 objects.

Proof: Suppose that each box contains at most one object. Then there must be at most n objects in all. But this is false, since there are $n+1$ objects. Thus some box must contain at least 2 objects.

This combinatorial principle was first used explicitly by Dirichlet (1805-1859). Even though it is extremely simple, it can be used in many situations, and often in *unexpected* situations. Note that the principle asserts the *existence* of a box with more than one object, but does not tell us anything about which box this might be.

In problem solving, the difficulty of applying the pigeonhole principle consists in figuring out which are the 'objects' and which are the 'boxes'.

THE PIGEONHOLE PRINCIPLE

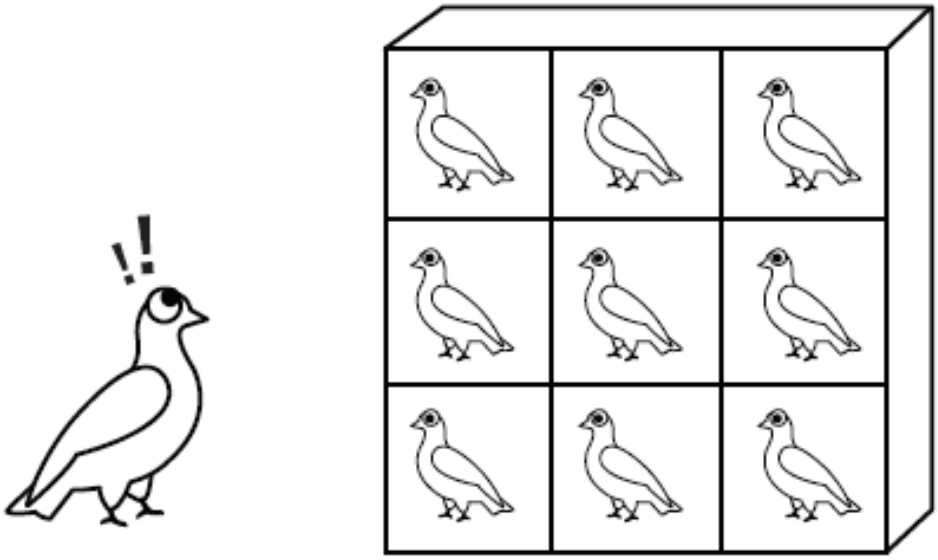

Problem 1. Prove that in a group of three people, there must be two of the same sex.

Solution. There are only $n = 2$ sexes, but we have $n + 1 = 3$ people. Here the sexes are the 'boxes', and the people are the 'objects'.

Problem 2. Prove that among 13 people, there are two born in the same month.

Solution. There are $n = 12$ months ('boxes'), but we have $n+1 = 13$ people ('objects'). Therefore two people were born in the same month.

Exercise 1. How many people do you need to be able to say with certainty that two have the same birthday?

Problem 3. There are 8 guests at a party and they sit around an octagonal table with one guest at each edge. If each place at the table is marked with a different person's name and initially everybody is sitting in the wrong place, prove that the table can be rotated in such a way that at least 2 people are sitting in the correct places.

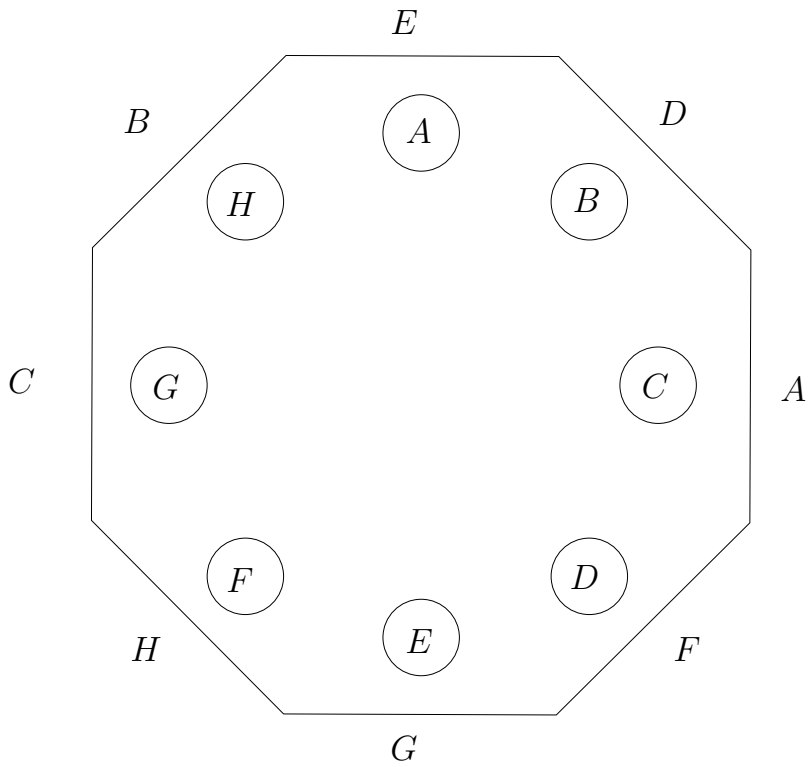

Solution. A typical arrangement is shown below, where the people are marked A, B, C, D, E, F, G, H, and the placenames are marked in circles. In this example, everybody is sitting in the wrong place; for example, guest E is sitting in guest A's place.

For each guest seated around the table, consider that person's *distance to their name* (measured, let's say, clockwise around the table). Since each guest is sitting in the wrong place, the possible distances are $\{1, 2, 3, 4, 5, 6, 7\}$. So while there are 8 guests, there are only 7 possible distances. Therefore by the pigeonhole principle, two guests have the same distance (clockwise) to their name. So rotating the table anticlockwise through this distance will ensure that both of these guests are seated in the correct places. As an illustration, notice that in the picture above, guests D and F are both at distance 2 from their correct positions, so rotating the table 2 places anticlockwise will seat them both correctly.

Problem 4. Seven points lie inside a hexagon of side length 1. Show that two of the points whose distance apart is at most 1.

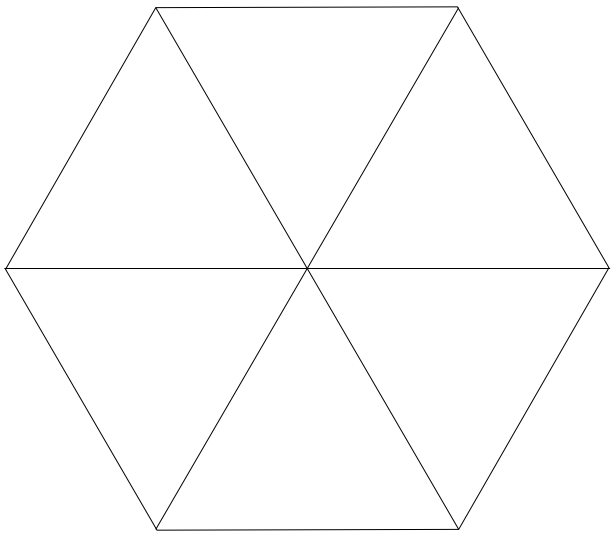

Solution. Partition the hexagon into six parts as shown below. Now there are six parts (boxes), into which seven points (objects) are distributed. So some part contains at least 2 points. These points must be within distance 1 of each other.

Exercise 2. Five points lie inside a rectangle of dimensions 3×4. Show that two of the points are at most a distance $\sqrt{5}$ apart.

Problem 5. Suppose we have 27 *distinct* odd positive integers all less than 100. ['Distinct' means that no two numbers are equal]. Show that there is a pair of numbers whose sum is 102. What if there were only 26 odd positive integers?

Solution. There are 50 positive odd numbers less than 100:

$$\{1, 3, 5, \cdots, 99\} .$$

We can partition these into subsets as follows:

$$\{1\}, \{3, 99\}, \{5, 97\}, \{7, 95\}, \{9, 93\}, \cdots, \{49, 53\}, \{51\}.$$

Note that the sets of size 2 have elements which add to 102. There are 26 subsets (boxes) and 27 odd numbers (objects). So at least two numbers (in fact, exactly two numbers) must lie in the same subset, and therefore these add to 102.

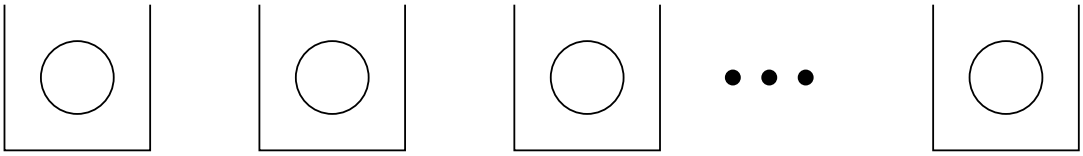

Note on the pigeonhole principle: What if n objects are placed in n boxes? Well, then we *cannot* assert that some box contains at least 2 objects. But note that the only way this can be avoided is if *all* of the boxes contain *exactly one* object.

Problem 6. There are n people present in a room. Prove that among them there are two people who have the same number of acquaintances in the room.

Solution. Each person may have between 0 and $n-1$ acquaintances (inclusive). We imagine labelling each person with the number of acquaintances that person has. We have n people, and n possible values for the labels. We would like to show that some two people have the same label value. If there were more people than label values, we would be finished. But since there is the same number of label values as people, we appear to be stuck.

However, observe that the only way that no two people have the same label value is that everyone has a different label. Thus one person knows nobody, one person knows 1 person, and so on, and finally one person knows $n-1$ people. But this last person then knows everyone else, and in particular this means that there cannot be a person who knows nobody. This contradiction shows that there must indeed be two people who have the same number of acquaintances in the room.

The "Generalized" Pigeonhole Principle: If $kn + 1$ objects are placed in n boxes, then some box contains at least $k+1$ objects.

Proof: Suppose that each box contains at most k objects. Then there must be at most kn objects in all. But this is false, since there are $kn + 1$ objects. Thus some box must contain at least $k + 1$ objects.

Problem 7. Show that in a group of 15 people, at least three were born on the same day of the week.

Solution. We have $15 = 2(7)+1$ people (objects), and 7 weekdays (boxes). Here $k = 2$, $n = 7$. Therefore three people were born in the same day of the week.

Exercise 3. How many people do you need to be able to assert with certainty that three have the same birthday?

Problem 8. In any group of six people, prove that there are either 3 mutual friends or 3 mutual strangers.

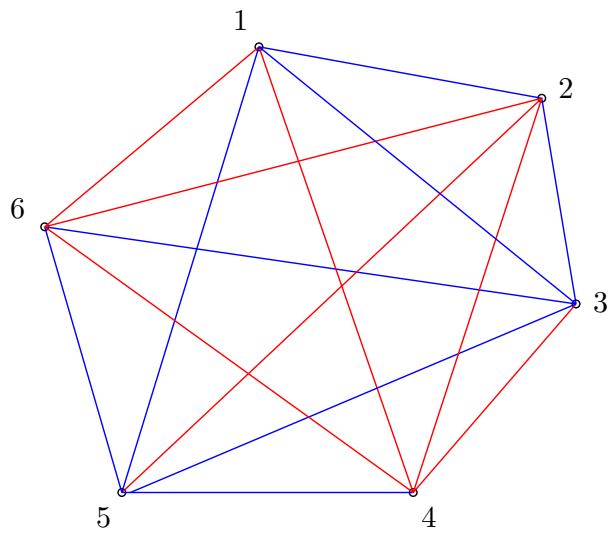

Solution. We can draw a diagram for this problem as follows. Represent the six people by six points in space labelled $1, 2, 3, 4, 5, 6$, and we draw a red edge connecting two points if those people are friends, and a blue edge connecting them if they are strangers. Thus each pair of points is connected by either a red or blue line. We wish to prove that in this configuration, there exists a triangle all of whose edges are the same colour. An example of an edge labelling is shown below; in this example, 146 is a red triangle.

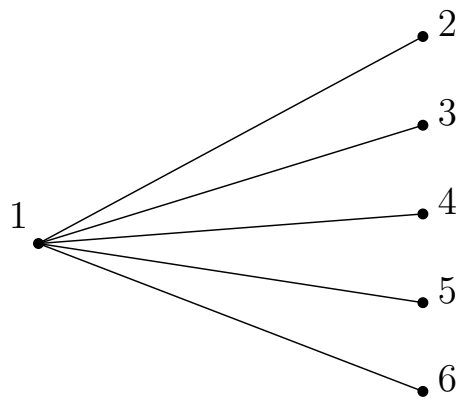

Label the points $1, 2, 3, 4, 5, 6$, and let 36 denote the edge connecting point 3 and point 6, etc. To solve this problem, we begin by considering all the edges emanating from point 1.

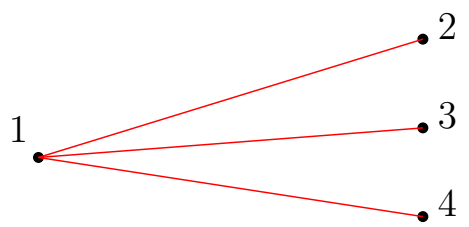

There are 5 of these, but only two colours to paint them, red or blue. Therefore the pigeonhole principle guarantees that at least 3 of them have the same colour. [Here we have $k = 2$ and $n = 2$, i.e. $kn + 1 = 5$ objects placed in $n = 2$ boxes.] Suppose, without loss of generality, that 12, 13 and 14 all have the same colour, let's say they are all red.

If any of 23, 24, 34 is red then we have a red triangle; for example, if 23 is red then the triangle 123 is red. Thus we may assume that 23, 24, 34 are all blue.

But then the triangle 234 is a blue triangle! Therefore there must exist a triangle all of whose edges are the same colour.

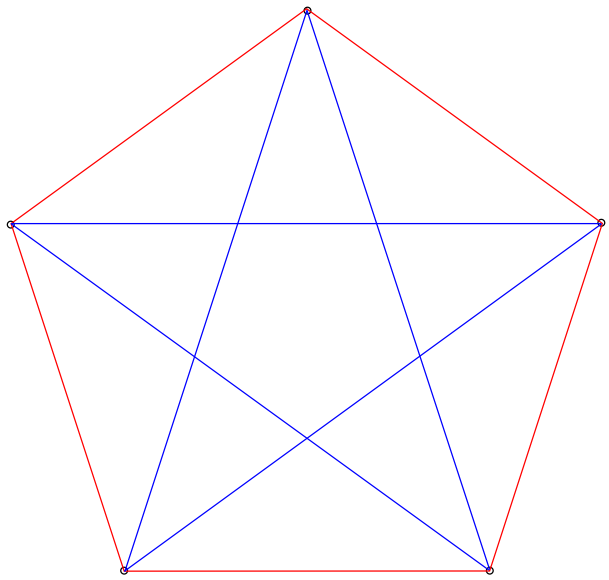

Note that with 5 points, it is possible to colour all the edges red or blue without creating a 'monochromatic' triangle; such a colouring is shown below.

Exercise 4. [Difficult.] In the previous problem, prove that you can actually find *two* monochromatic triangles!

[Hint to get you started: From the previous problem we know that there is *one* monochromatic triangle. Suppose without loss of generality that 123 is a red triangle. Now consider the pair of edges 15 and 25. Can anything be said regarding these?]

Note on the generalized pigeonhole principle: What if kn objects are placed in n boxes? This means that we cannot assert that some box contains at least $k+1$ objects. But note that the only way this can be avoided is if *all* of the boxes contain *exactly* k objects.

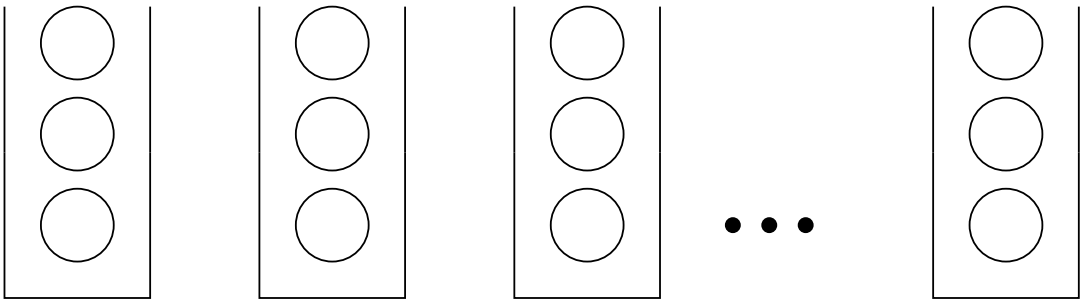

Exercise 5. Seven boys and five girls are seated (in an equally spaced fashion) around a table with 12 chairs. Prove that there are two boys sitting opposite each other.

Exercise 6. Each square of a 3×7 board is coloured black or white. Prove that, for any such colouring, the board contains a subrectangle whose four corners are the same colour.

Exercise 7. The *digital sum* of a number is defined as the sum of its decimal digits. For example, the digital sum of 386 is $3+8+6 = 17$.

(a): 35 two-digit numbers are selected. Prove that there are three of them with the same digital sum.

(b): 168 three-digit numbers are selected. Prove that it is possible to find eight of them of them with the same digital sum. Note that in the above, the first digit of a number is not allowed to be 0.